Meteor Measuring

Measure the objects along the line as accurately as you can. Write your answers in centimetres.

1. _____cm

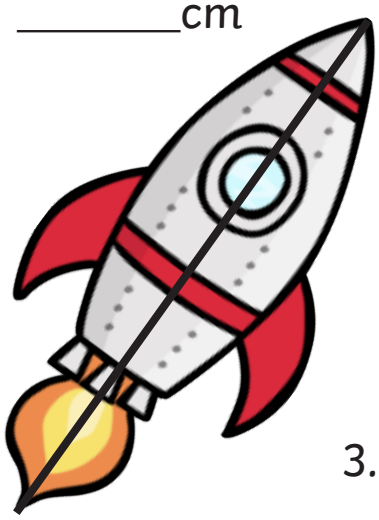

2. _____cm

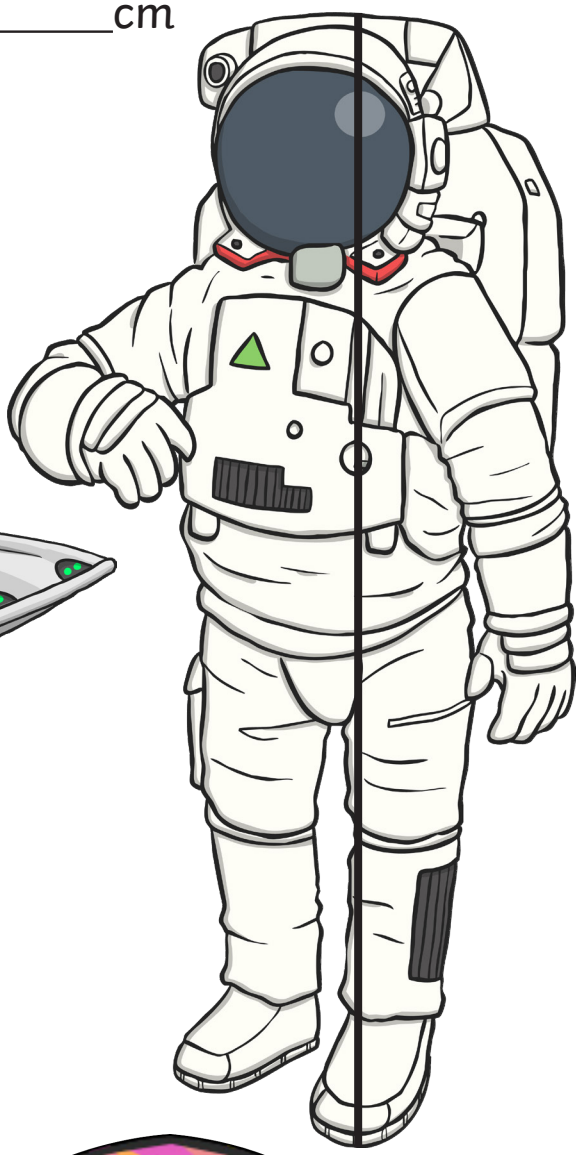

3. _____cm

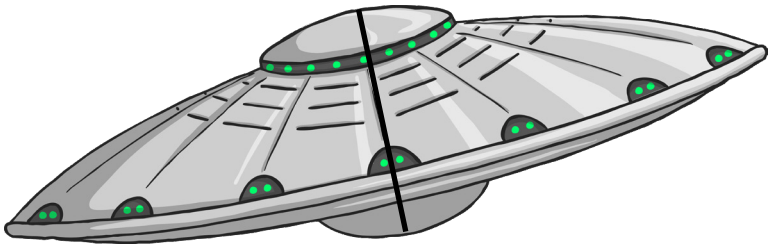

4. _____cm

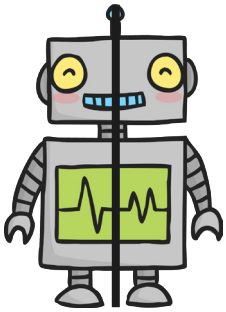

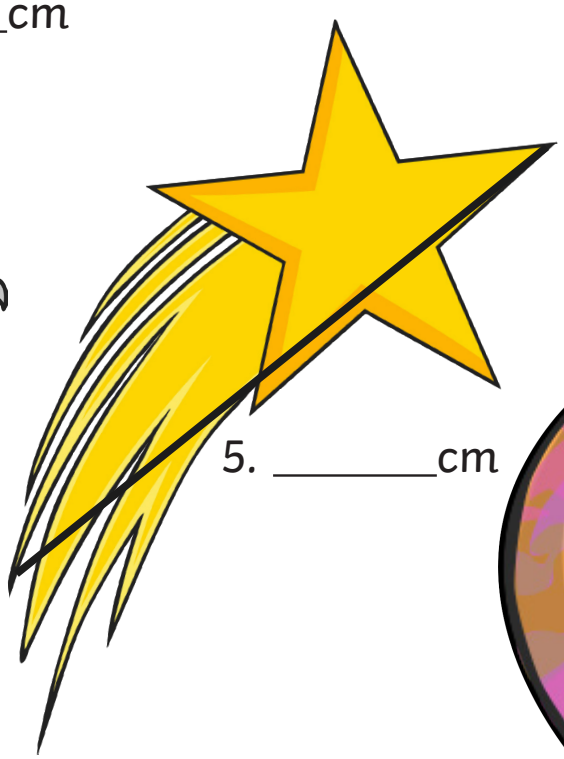

5. _____cm

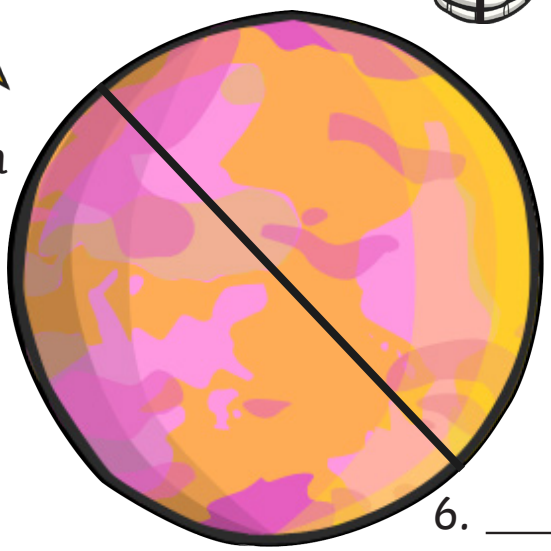

6. _____cm

visit twinkl.com

Meteor Measuring

Measure the objects along the line as accurately as you can. Write your answers in centimetres.

1. _____cm

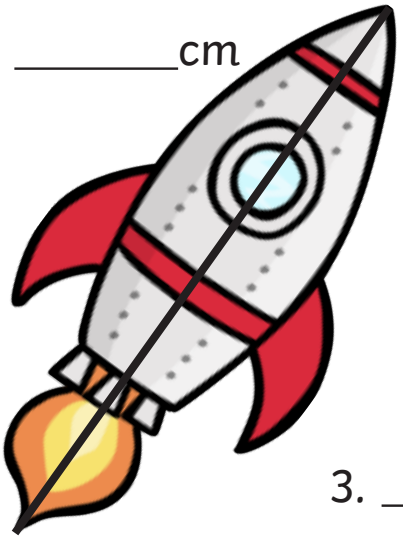

2. _____cm

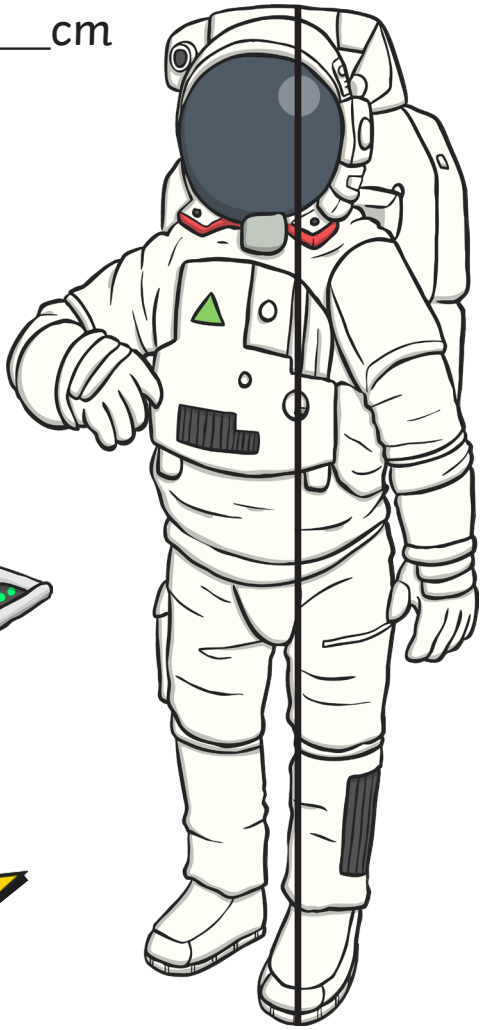

3. _____cm

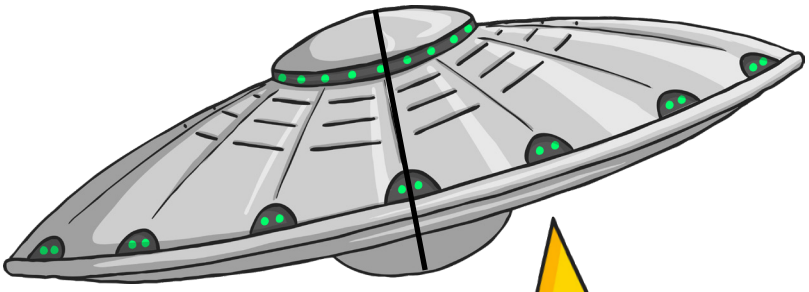

4. _____cm

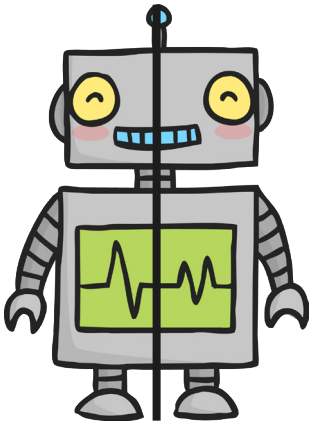

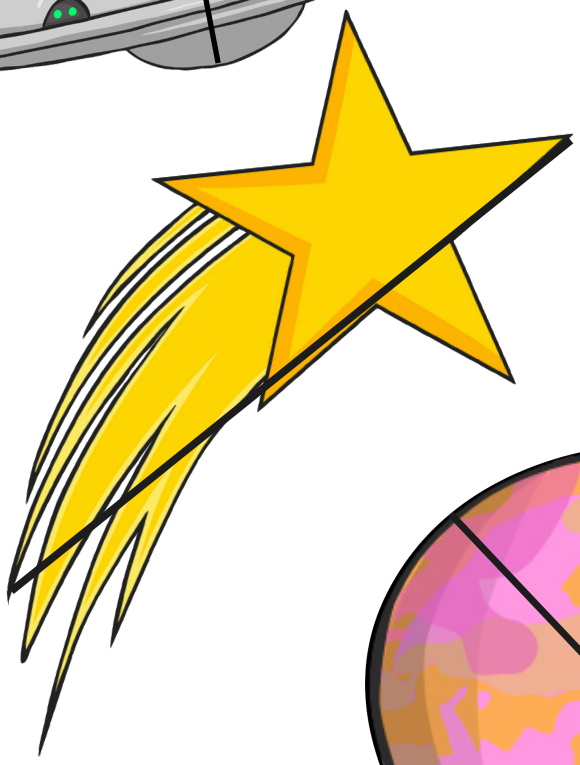

5. _____cm

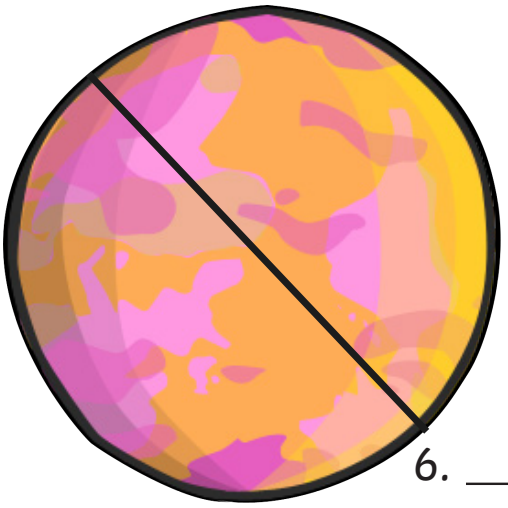

6. _____cm

visit twinkl.com

Meteor Measuring

Answers

MA	HA
1. 8cm	1. 8.5cm
2. 15cm	2. 13.5cm
3. 3cm	3. 3.5m
4. 4cm	4. 5.5cm
5. 9cm	5. 9.5cm
6. 7cm	6. 6.5cm